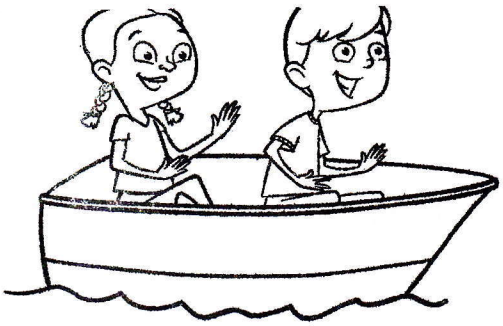

Name: The Boat makers

Float Your Boat Record Sheet

1.

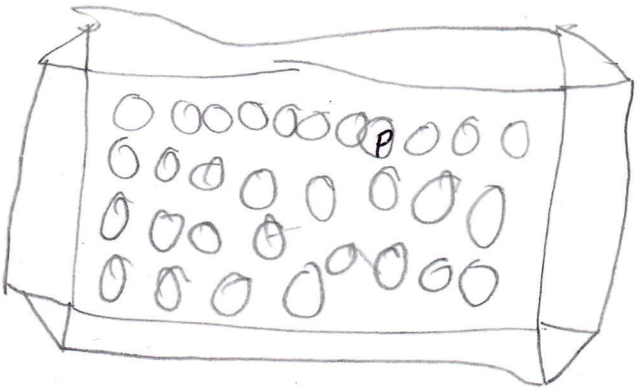

Draw a picture of your boat in the box below.

2. How many pennies can your boat hold without sinking?

66
- 20
40

Prediction	Actual Result
20	66

3. Did your boat hold more or fewer pennies than you predicted? more pennies

4. The difference between the prediction and the actual result was 40 pennies.

©Lakeshore

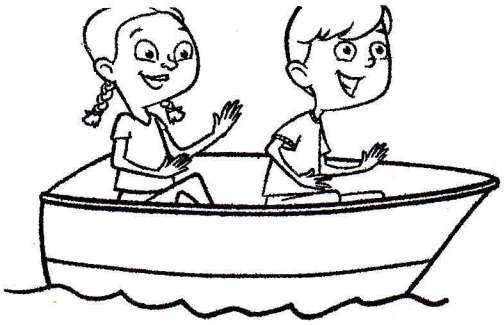

Name: Reece

Float Your Boat Record Sheet

1.

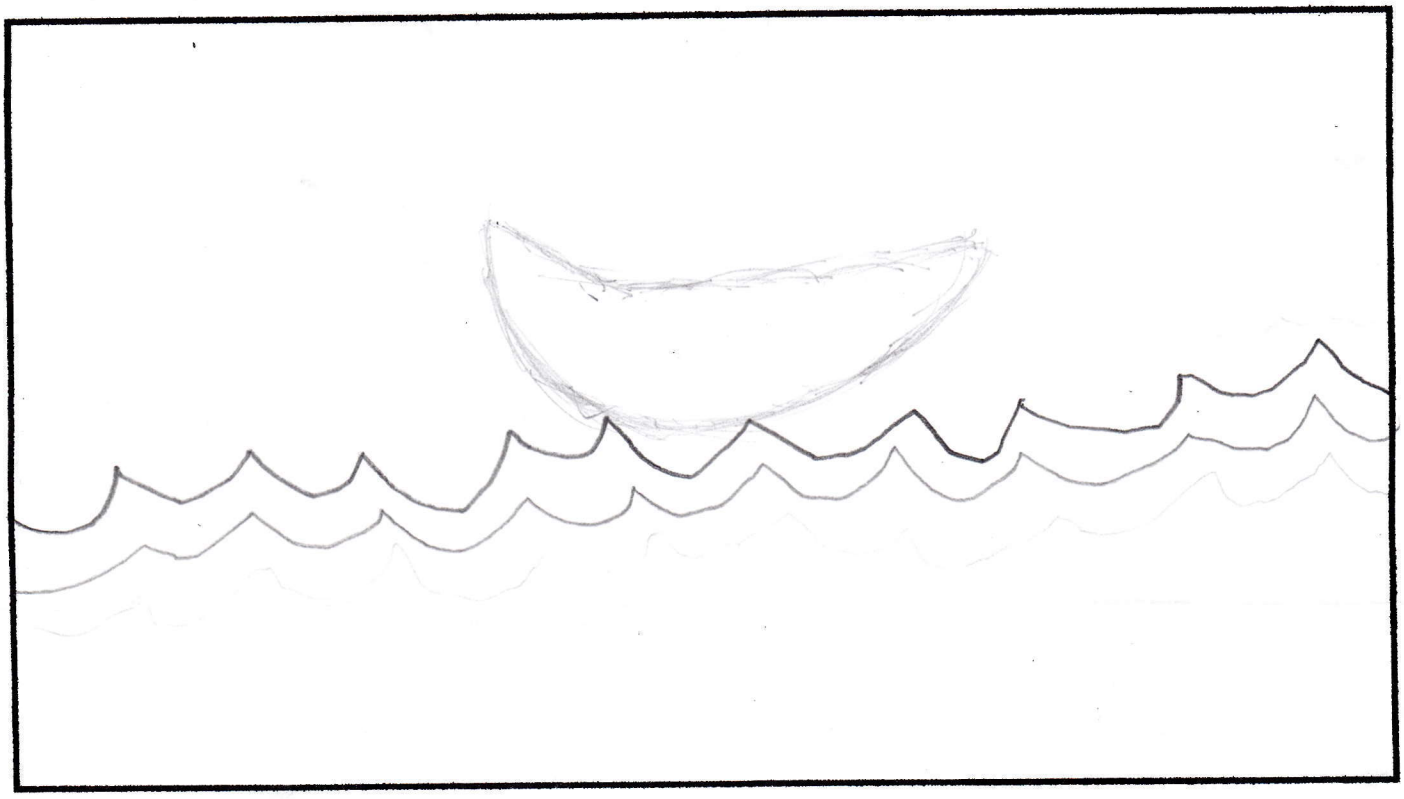

Draw a picture of your boat in the box below.

2. How many pennies can your boat hold without sinking?

Prediction	Actual Result
10	25

3. Did your boat hold more or fewer pennies than you predicted? more

4. The difference between the prediction and the actual result was _____ pennies.

©Lakeshore

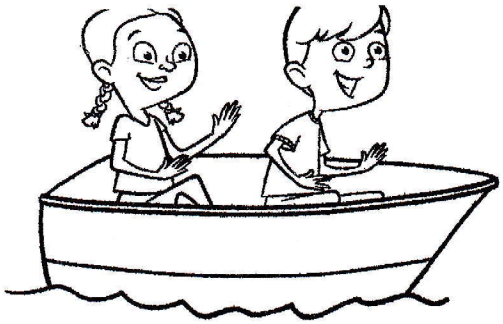

Name: the boat e mak

Float Your Boat Record Sheet

1.

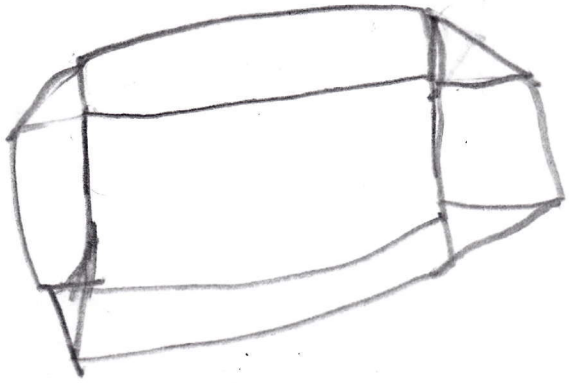

Draw a picture of your boat in the box below.

2. How many pennies can your boat hold without sinking?

Prediction	Actual Result
60	

3. Did your boat hold more or fewer pennies than you predicted? _____

4. The difference between the prediction and the actual result was 40 pennies.

©Lakeshore

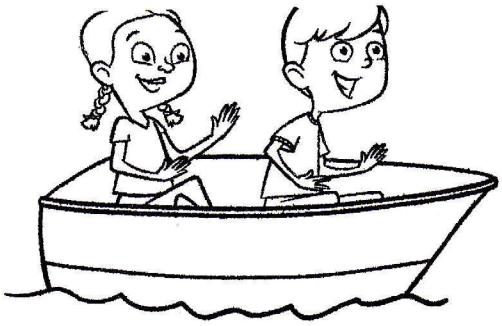

Name: The boat makers

Float Your Boat Record Sheet

1.

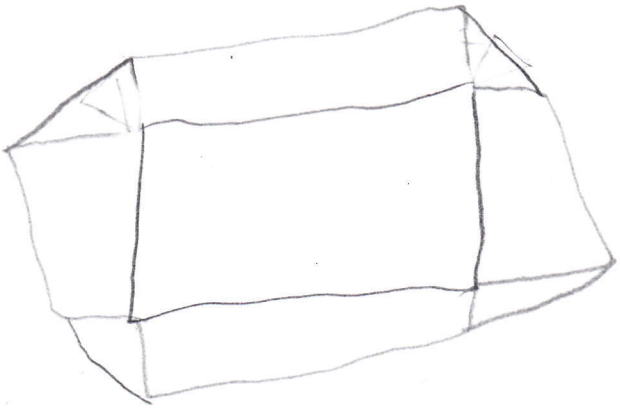

Draw a picture of your boat in the box below.

2. How many pennies can your boat hold without sinking?

Prediction	Actual Result
20	66

3. Did your boat hold more or fewer pennies than you predicted? more pennies

4. The difference between the prediction and the actual result was 40 pennies.

©Lakeshore

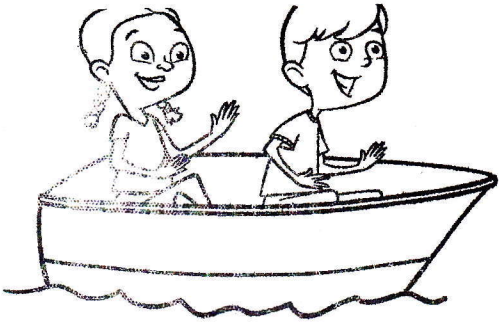

Name: The boat makers

Float Your Boat Record Sheet

Keiana

1.

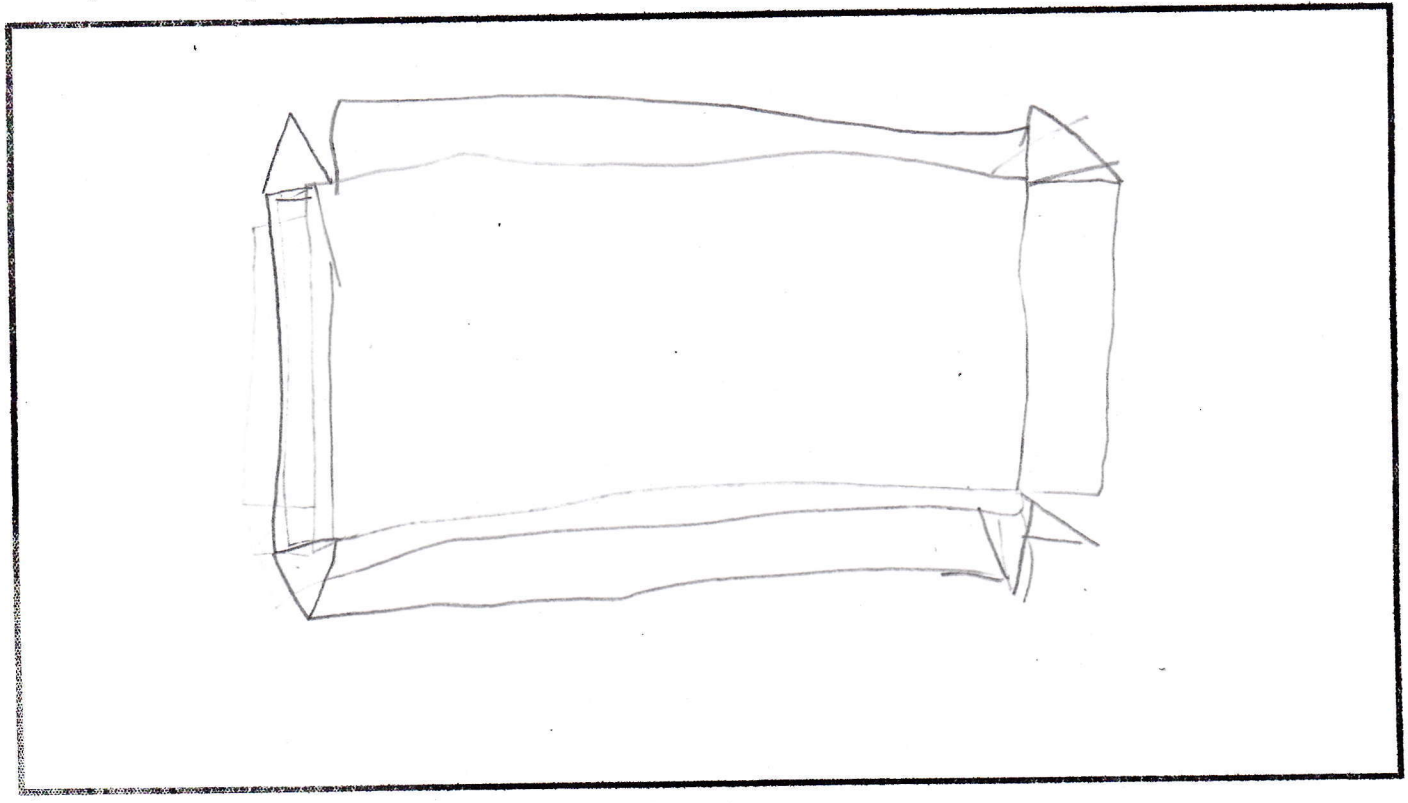

Draw a picture of your boat in the box below.

2. How many pennies can your boat hold without sinking?

Prediction	Actual Result
20	66

3. Did your boat hold more or fewer pennies than you predicted? more

4. The difference between the prediction and the actual result was 46 pennies.

$$\begin{array}{r} 66 \\ -20 \\ \hline 46 \end{array}$$

©Lakeshore

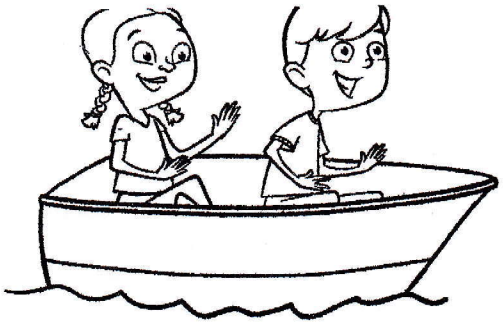

Name: Nahil

Float Your Boat Record Sheet

1.

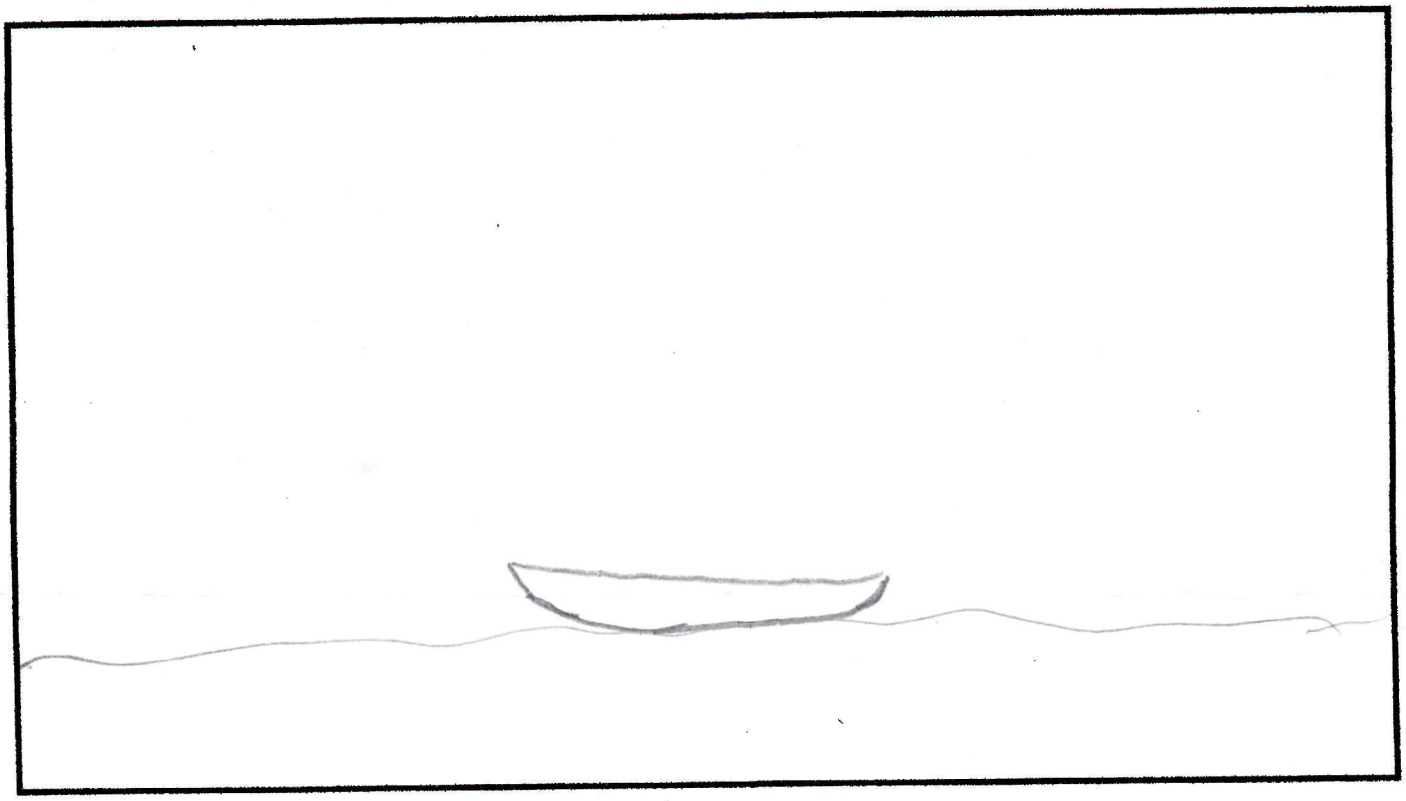

Draw a picture of your boat in the box below.

2. How many pennies can your boat hold without sinking?

Prediction	Actual Result
10	19

3. Did your boat hold more or fewer pennies than you predicted? More

4. The difference between the prediction and the actual result was more pennies.

©Lakeshore

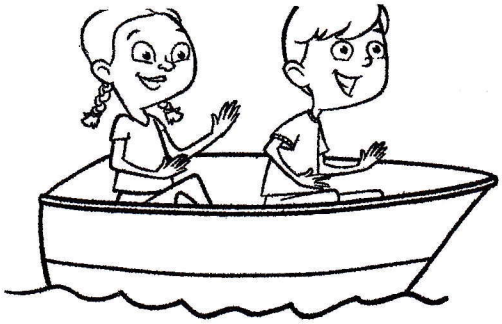

Name: Aneia

Float Your Boat Record Sheet

Small boat

1.

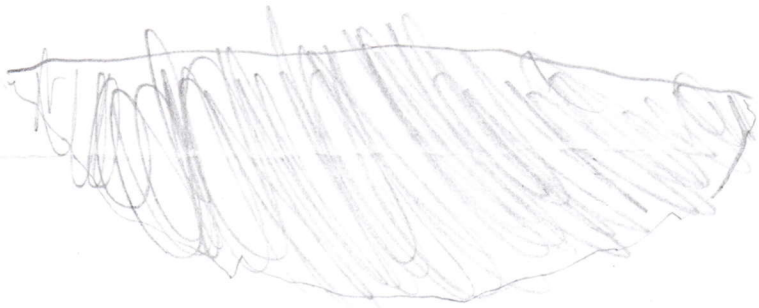

Draw a picture of your boat in the box below.

2. How many pennies can your boat hold without sinking?

Prediction	Actual Result
10	19

3. Did your boat hold more or fewer pennies than you predicted? more

4. The difference between the prediction and the actual result was nine more pennies.

©Lakeshore

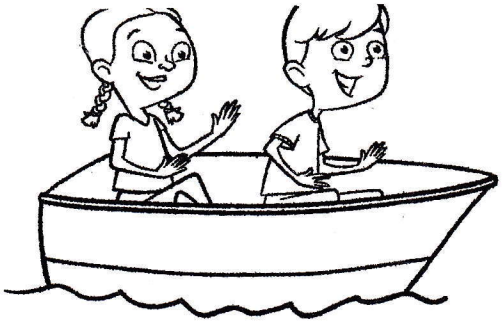

Name: Grace

Float Your Boat Record Sheet

1.

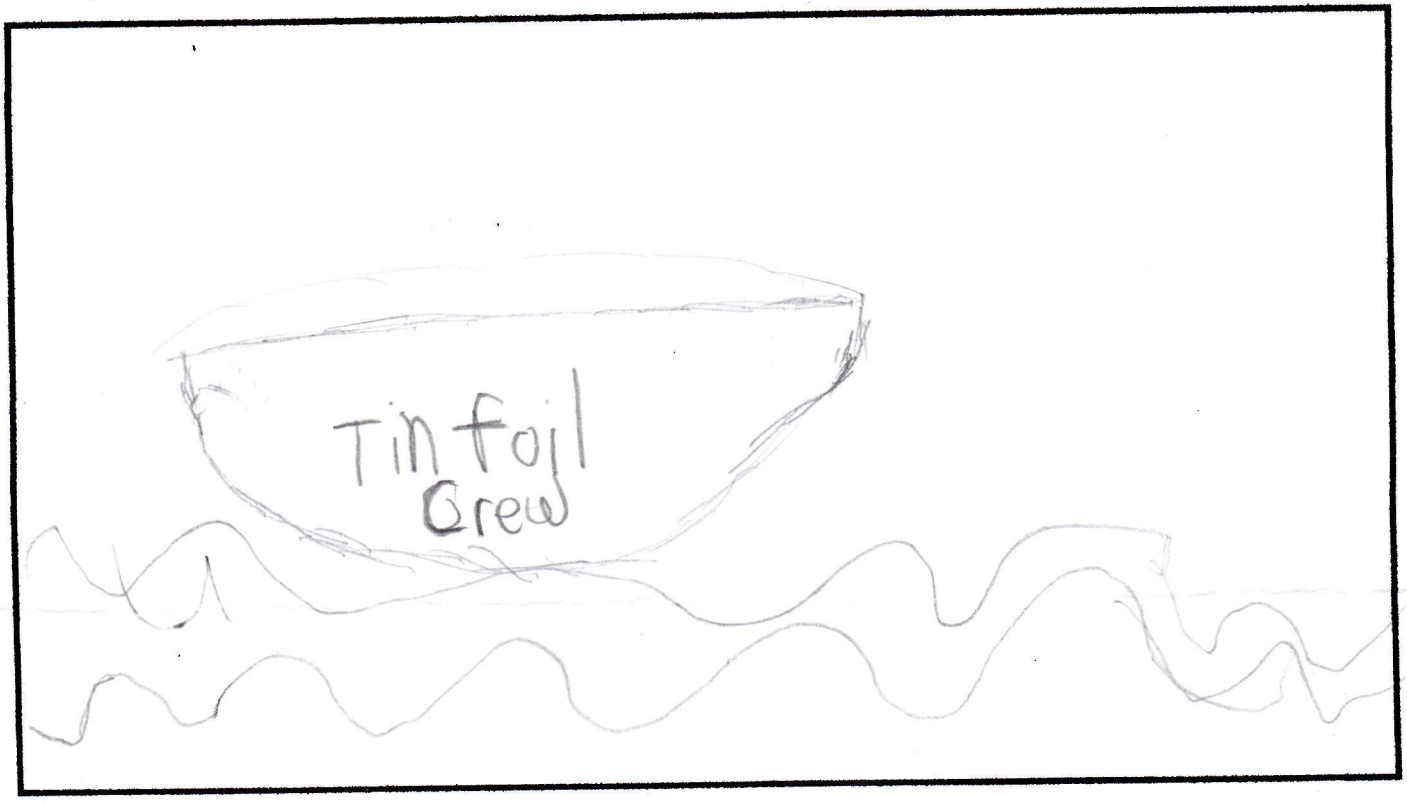

Draw a picture of your boat in the box below.

2. How many pennies can your boat hold without sinking?

Prediction	Actual Result
10	25

3. Did your boat hold more or fewer pennies than you predicted? more

4. The difference between the prediction and the actual result was 15 pennies.

©Lakeshore

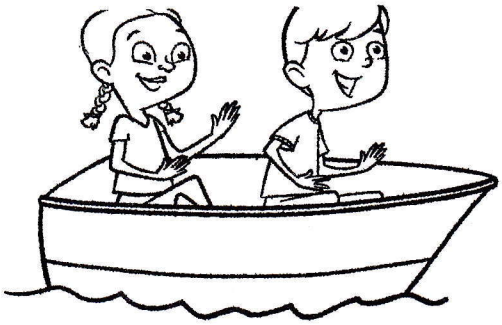

Name: Miya

Float Your Boat Record Sheet

1.

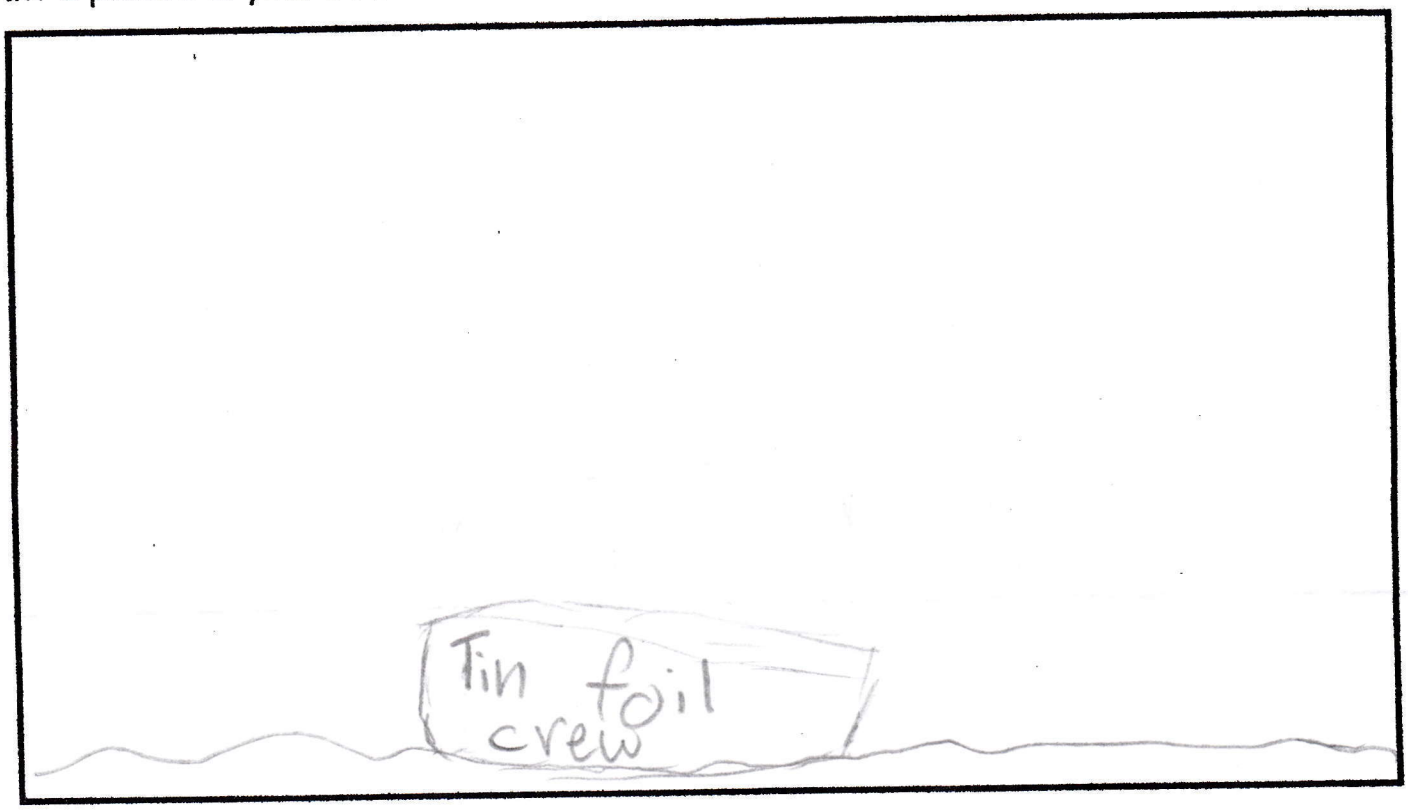

Draw a picture of your boat in the box below.

2. How many pennies can your boat hold without sinking?

Prediction	Actual Result
10	25

3. Did your boat hold more or fewer pennies than you predicted? more

4. The difference between the prediction and the actual result was 15 pennies.

©Lakeshore

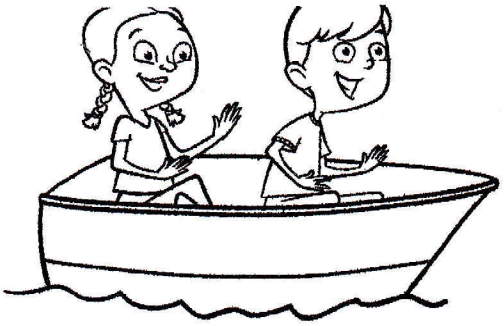

Name: Emi Wunder

Float Your Boat Record Sheet

1.

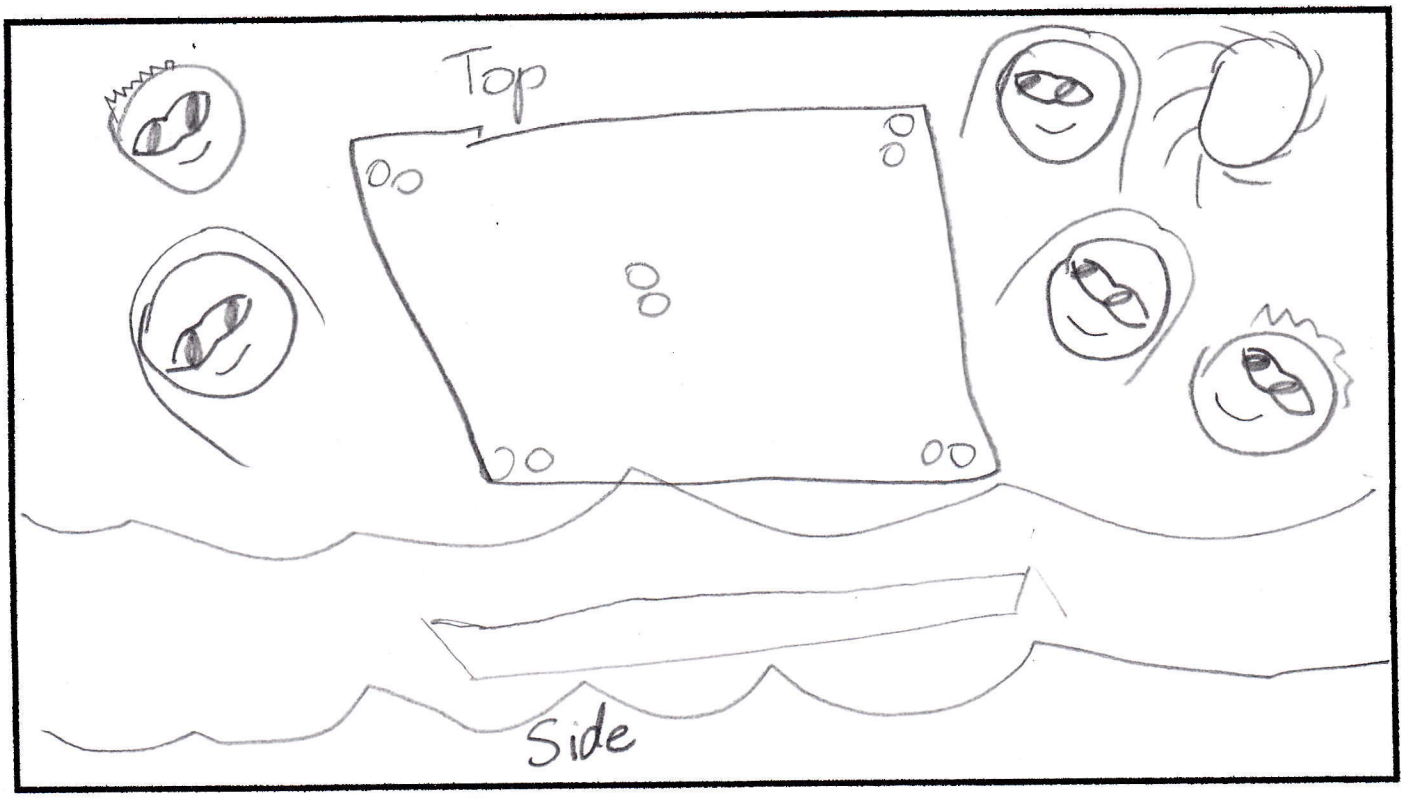

Draw a picture of your boat in the box below.

2. How many pennies can your boat hold without sinking?

Prediction	Actual Result
10	71

3. Did your boat hold more or fewer pennies than you predicted? more

$$\begin{array}{r} 71 \\ -\ 10 \\ \hline 61 \end{array}$$

4. The difference between the prediction and the actual result was 61 pennies.

©Lakeshore

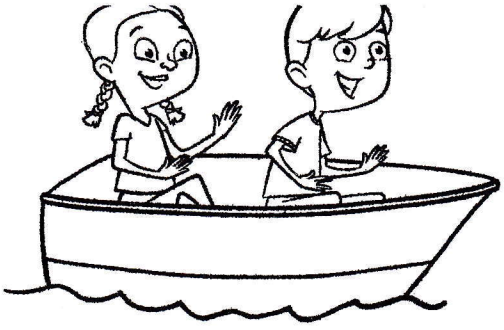

Name: Meleana

Float Your Boat Record Sheet

1.

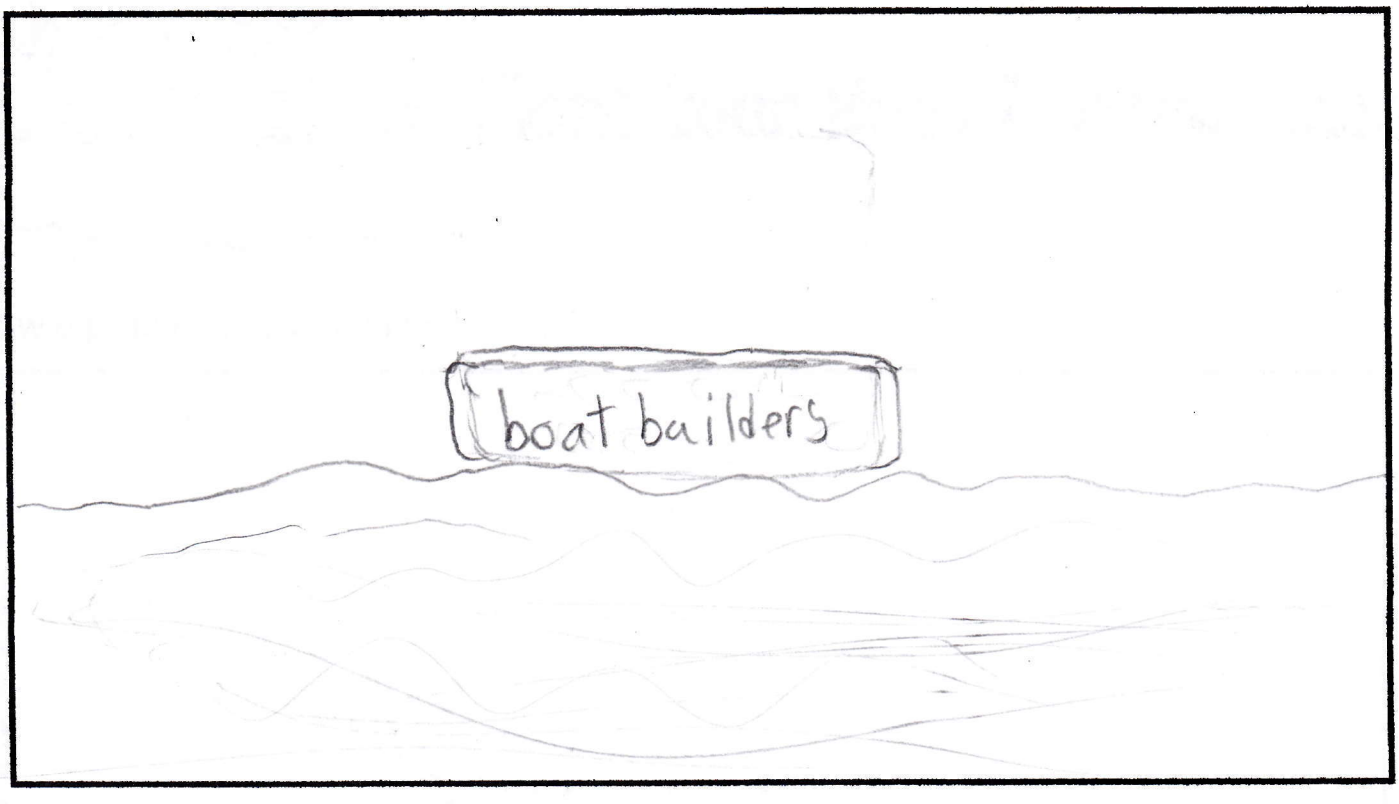

Draw a picture of your boat in the box below.

2. How many pennies can your boat hold without sinking?

Prediction	Actual Result
8	71

3. Did your boat hold more or fewer pennies than you predicted? More

4. The difference between the prediction and the actual result was youadd more pennies.

©Lakeshore